Name _____

Describing Trends and Writing Hypotheses About Causes – Student Activity Set

Environmental Trends and Hypotheses - 7

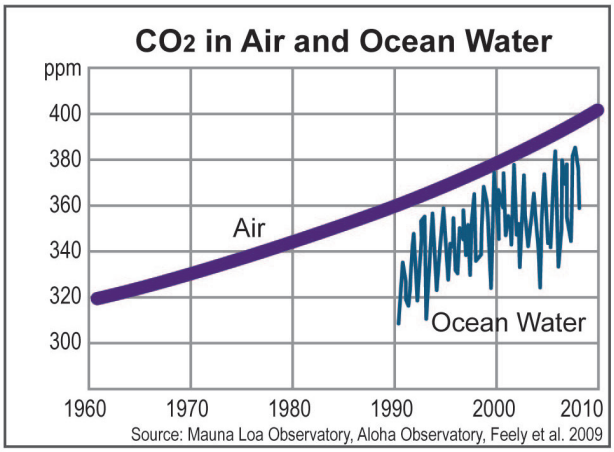

Describe the trend on this graph.

CO_2 in air has gone steadily upward. CO_2 in ocean water has also gone up, but with a lot of variation.

What do you think is the direct cause of the changes you describe?

CO_2 moves from the air to the ocean, but it goes in the top layer of water, and the mixing depends on waves, storms, and ocean currents.

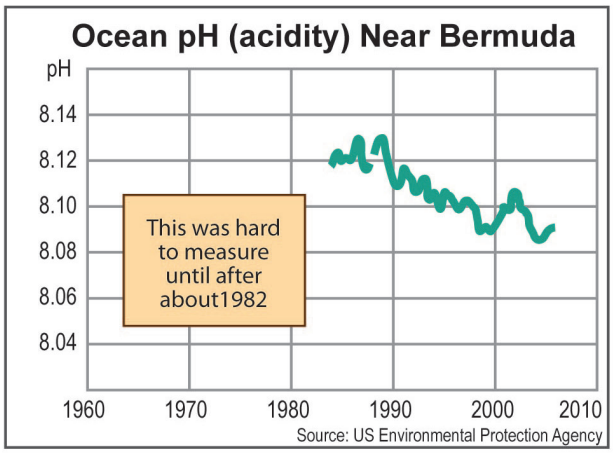

Describe the trend on this graph.

What do you think is the direct cause of the changes you describe?

Chemists say that CO_2 dissolving in water tends to make it more acid.

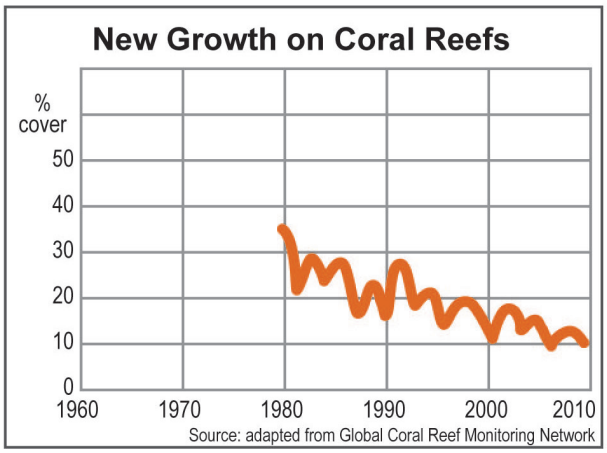

Describe the trend on this graph.

What do you think is the direct cause of the changes you describe?